







3 Ring Circus



Place a stamp on each stand. There should be 3 stamps in each box. Then, add up the value on all three stamps and write your answer in the corner of the box.

NAME _____